What's my Shape?

a 2-D Shape Game

Created By: Deana Kahlenberg
www.primarypunch.blogspot.com

What's my Shape?

2.G.1 Recognize and draw shapes having specified attributes, such as a given number of angles or a given number of equal faces.5 Identify triangles, quadrilaterals, pentagons, hexagons, and cubes.

Players: 2-4

Materials: 4 sentence strips, 4 paper clips, 1 set of Shape Cards, 4 Question Cards, chips/markers

Directions: (This game is played like Headbandz)

1.

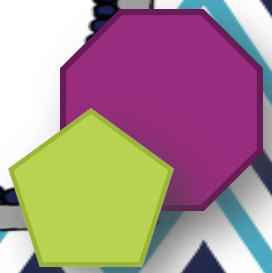

Laminate sentence strips and cards for durability, create "headbands" out of sentence strips. Put one paper clip on each headband. Each player puts on a Headband.
2. Players flip over shape cards without looking and attaches the card to their headband using the paper clip.
3. Players play in a clockwise manner by asking one question on their question card at a time about their shape. Players can take one guess each time they ask a question.
4. If a player guesses the shape correctly, they take one chip/marker and put a new card on their headband.
5. The first player to get 5 chips wins!

What's My Shape? Game Cards

circle 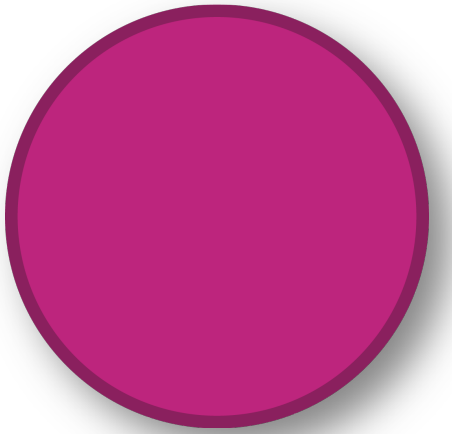	hexagon 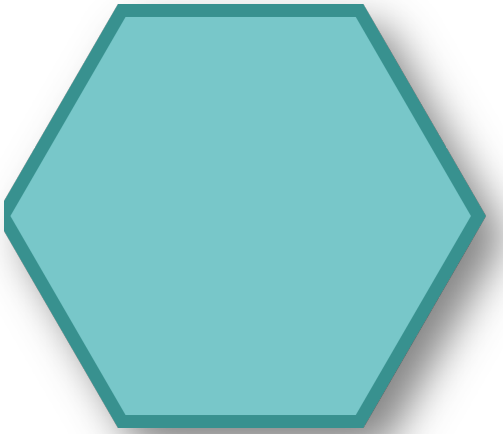	pentagon 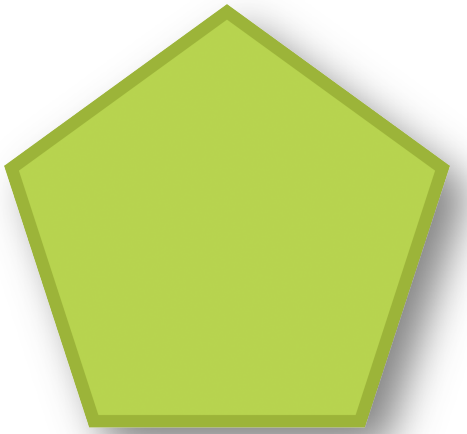
square 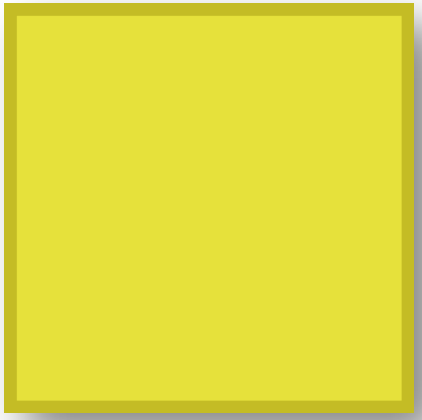	octagon 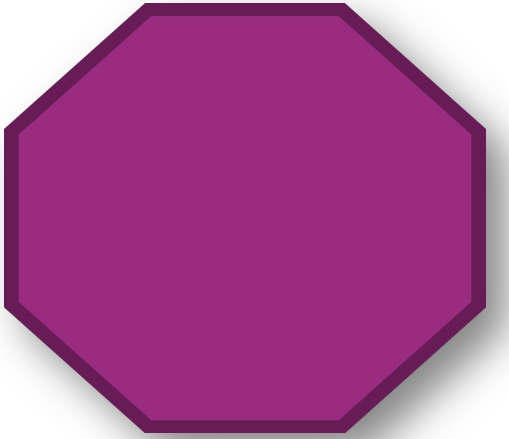	rectangle 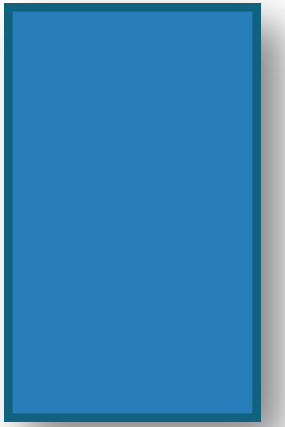

Created By: Deana Kahlenberg

What's My Shape? Game Cards

rhombus 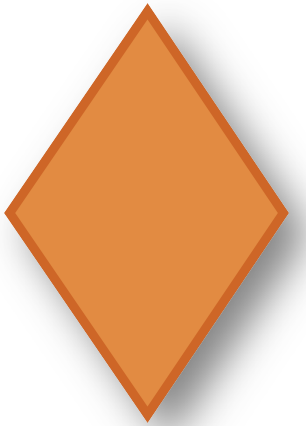	oval 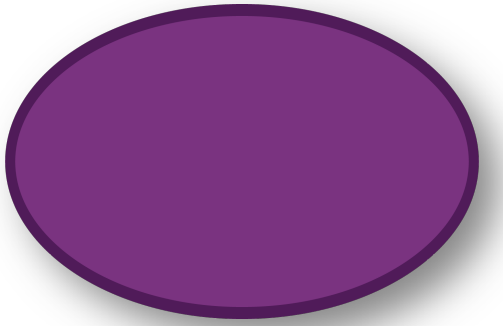	trapezoid 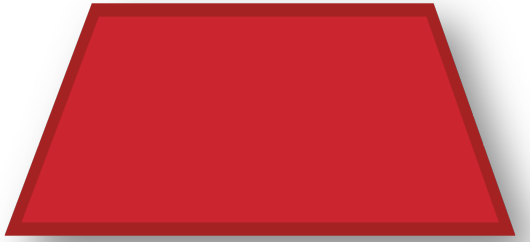
triangle 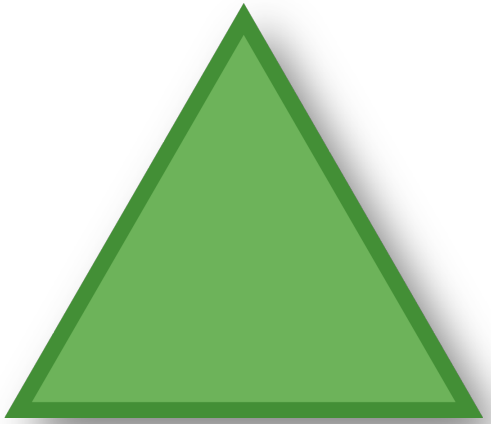	parallelogram 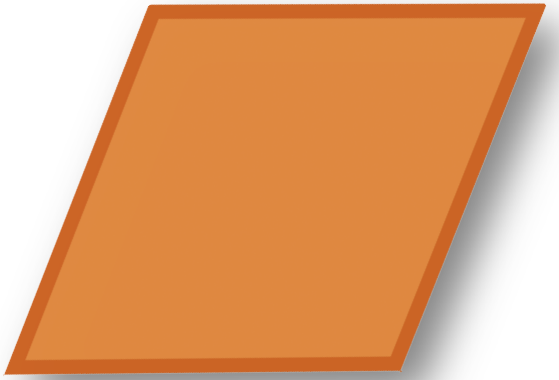	rectangle 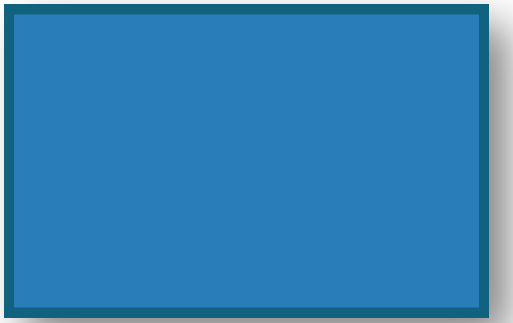

Created By: Deana Kahlenberg

What's My Shape? Game Cards

hexagon 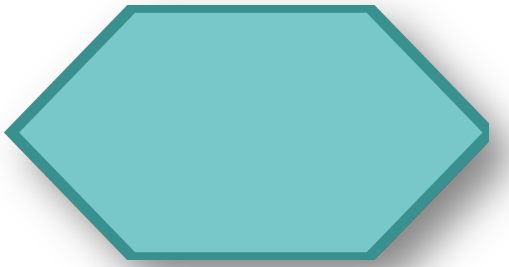	square 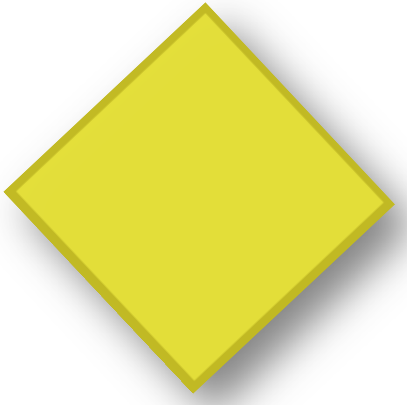	trapezoid 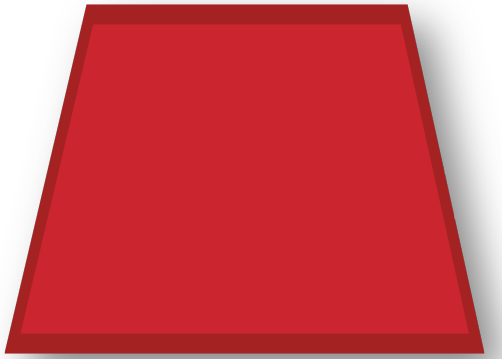
triangle 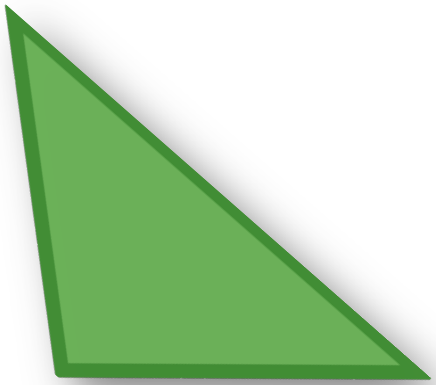	rhombus 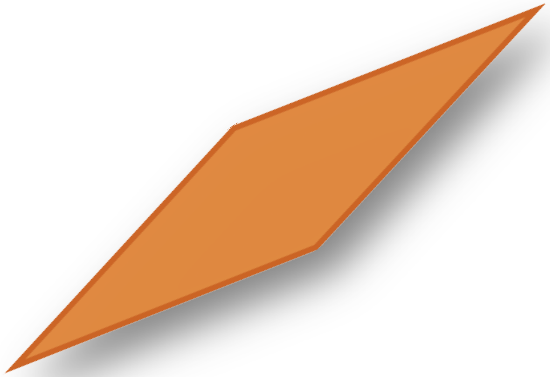	rectangle 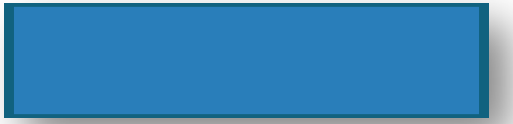

Created By: Deana Kahlenberg

What's My Shape? Game Cards

octagon 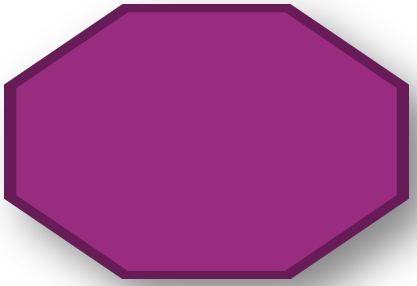	pentagon 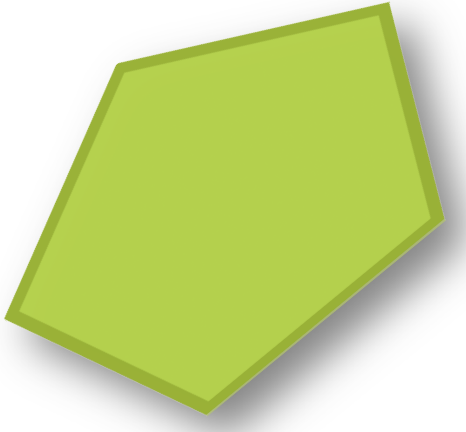	trapezoid 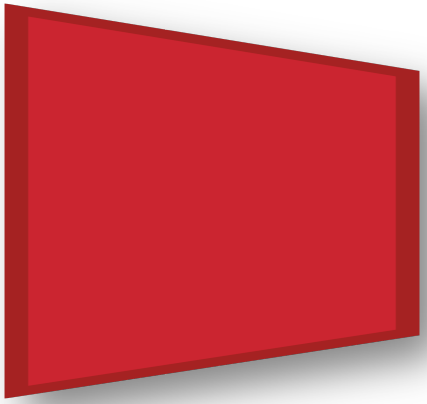
triangle 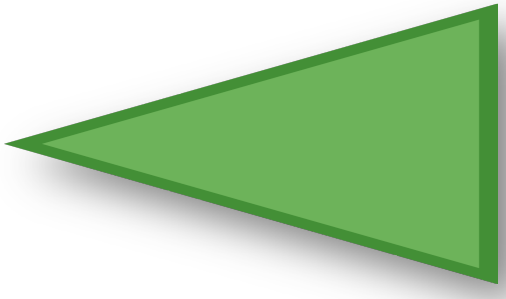	parallelogram 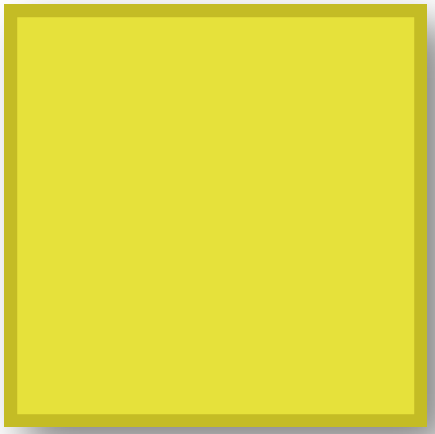	circle 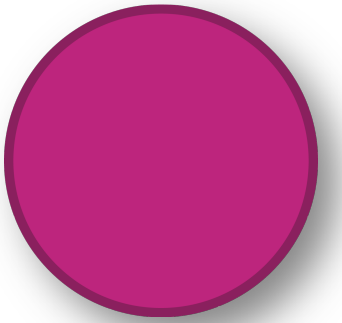

Created By: Deana Kahlenberg

What's my Shape?

Question Card

1. Is my shape round?
2. Is my shape longer than it is tall?
3. Does my shape have only three sides?
4. Does my shape have parallel sides?
5. Does my shape have right angles?
6. Does my shape have diagonal lines?
7. Does my shape have only four sides?
8. Does my shape have two long sides and two short sides?
9. Does my shape have only five sides?
10. Does my shape have only six sides?
11. Does my shape have only eight sides?

What's my Shape?

Question Card

1. Is my shape round?
2. Is my shape longer than it is tall?
3. Does my shape have only three sides?
4. Does my shape have parallel sides?
5. Does my shape have right angles?
6. Does my shape have diagonal lines?
7. Does my shape have only four sides?
8. Does my shape have two long sides and two short sides?
9. Does my shape have only five sides?
10. Does my shape have only six sides?
11. Does my shape have only eight sides?

Shape Reference Card

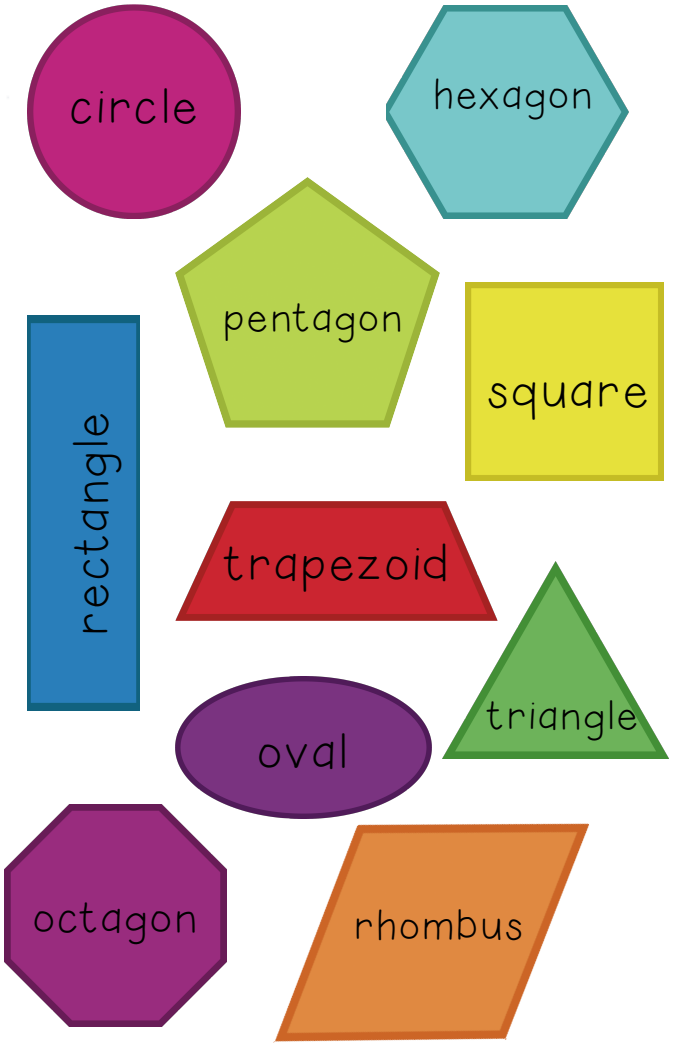

Shape Reference Card

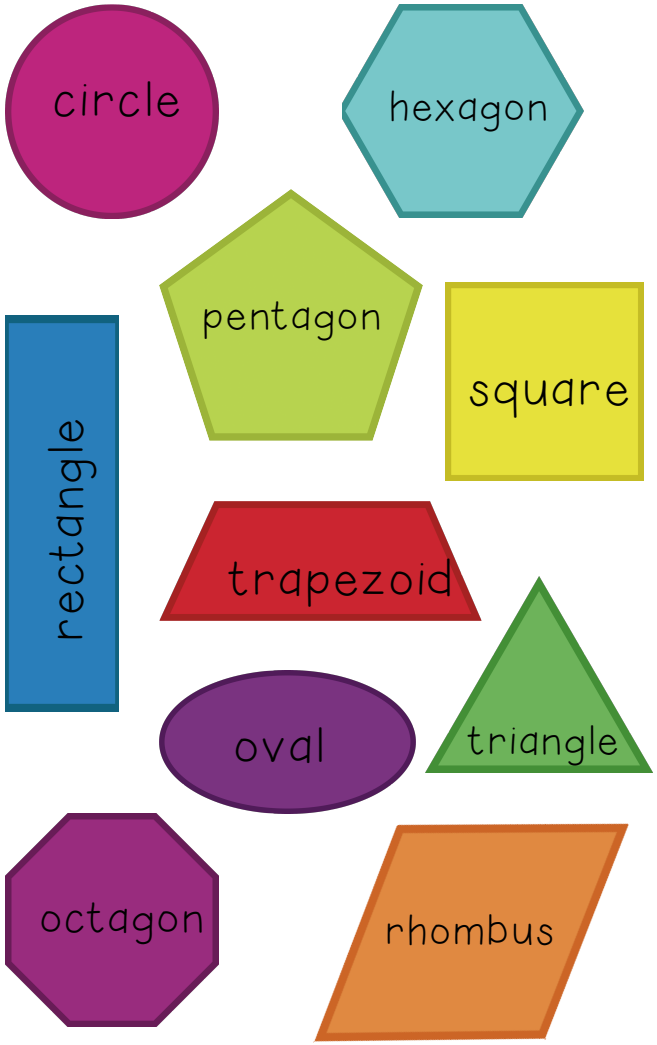

THANK YOU

Please visit www.primarypunch.blogspot.com
for more resources, activities and ideas!

The Fun Illustrations Were Purchased From: Zip-A-Dee Doo-Dah Designs

All graphics may be used for personal and commercial use. No additional licenses are required!

© 2012 Zip-A-Dee-Doo-Dah Designs | All Rights Reserved

Primary Punch

Frames by Teaching in a Small Town

hello fonts by Jen Jones